Horsing Around

Directions: Help Jen determine how much land she needs for her horses. If one horse needs five acres of land, calculate how many acres Jen will need for her horses.

HORSES	ACRES
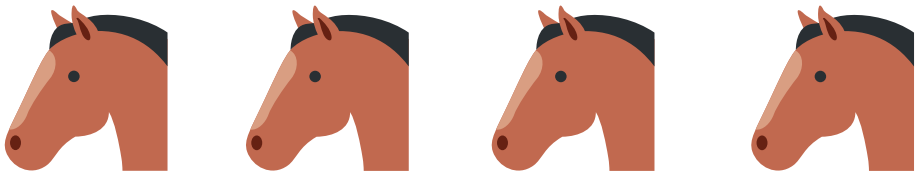	
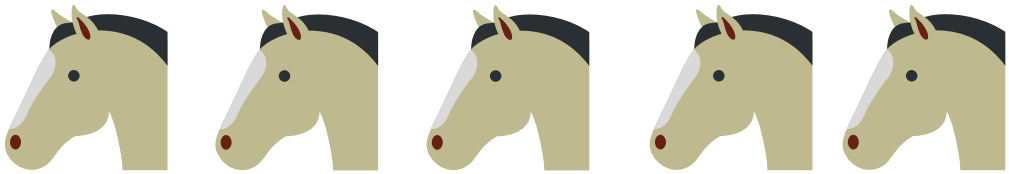	
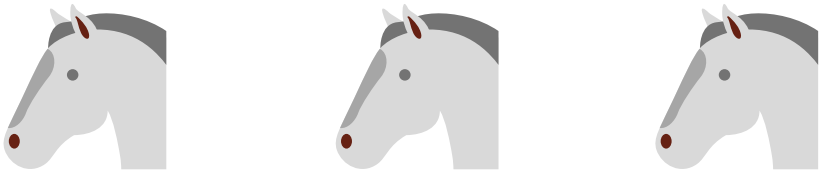	
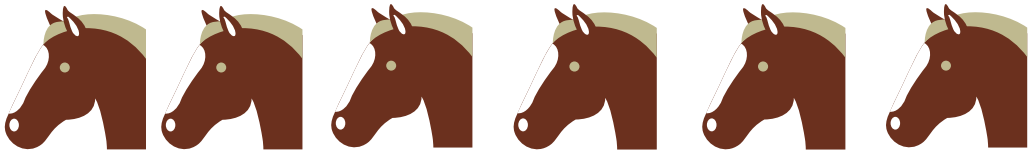	

Total number of horses_____ Total acreage_____

TEXAS YOUTH LIVESTOCK & AGRICULTURE